Paper Reference 1MA1/2F
Pearson Edexcel
Level 1/Level 2 GCSE (9−1)

Mathematics
Paper 2
(Calculator)
Foundation Tier

Thursday 6 June 2019 – Morning

Diagram Book

In the boxes below, write your name, centre number and candidate number.

Surname					
Other names					
Centre Number					
Candidate Number					

X54227A

Pearson

INSTRUCTIONS

There may be spare copies of some diagrams in case you need them.

THIS DIAGRAM BOOK MUST BE RETURNED WITH THE QUESTION PAPER AT THE END OF THE EXAMINATION.

Contents

Page	
4	Question 9
5	Question 9 (Spare copy)
6	Question 12
7	Question 13
8	Question 15
9	Question 16
10	Question 19
11	Question 19 (Spare copy)
12	Question 20(b)
13	Question 20(b) (Spare copy)
14	Question 21
15	Question 21 (Spare copy)
16	Question 22
17	Question 23
18	Question 24

Question 9

Key:

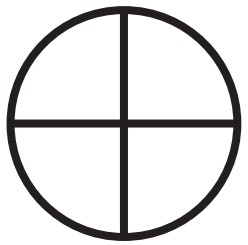

represents
8 vinyl records

Monday	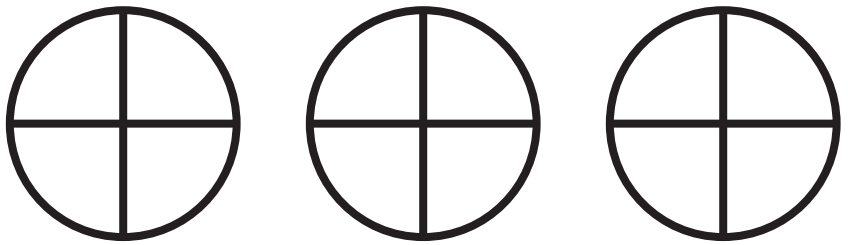
Tuesday	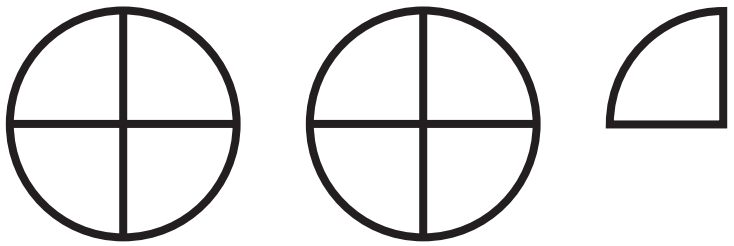
Wednesday	
Thursday	

Question 9

Key:

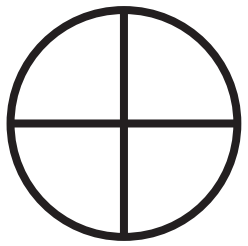

represents
8 vinyl records

Monday	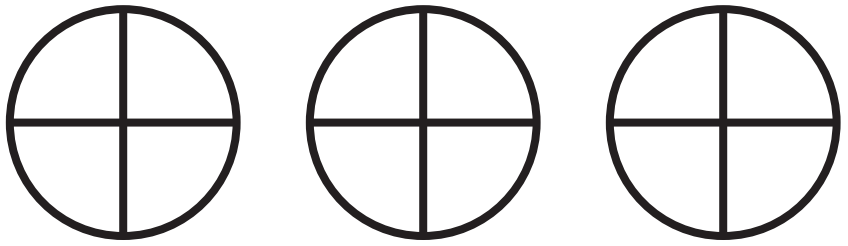
Tuesday	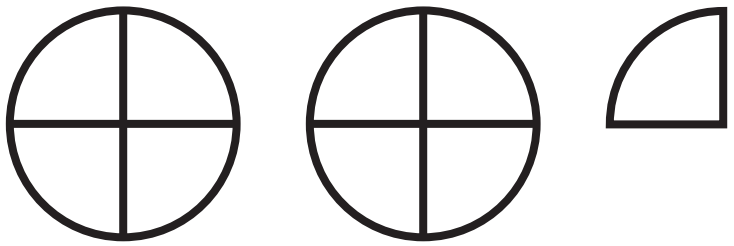
Wednesday	
Thursday	

Question 12

Brighton	07 22	07 29	07 32
London	09 00	08 32	08 48

Question 13

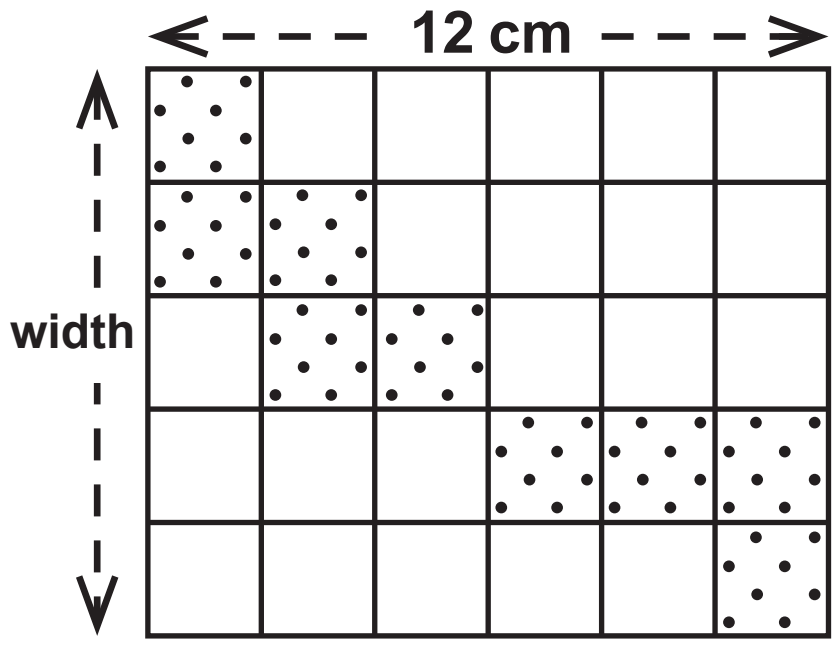

Question 15

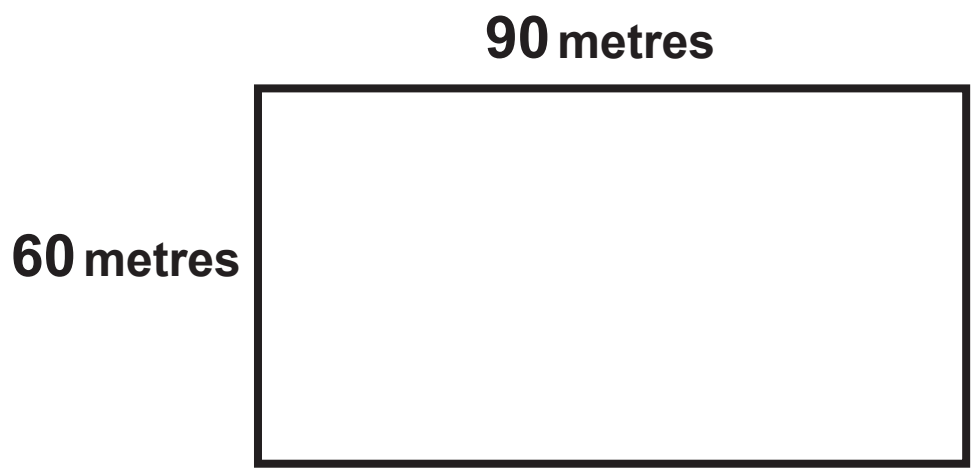

Question 16

Coin	Probability
A	0·33
B	0·033
C	$\frac{1}{3}$
D	30%

Question 19

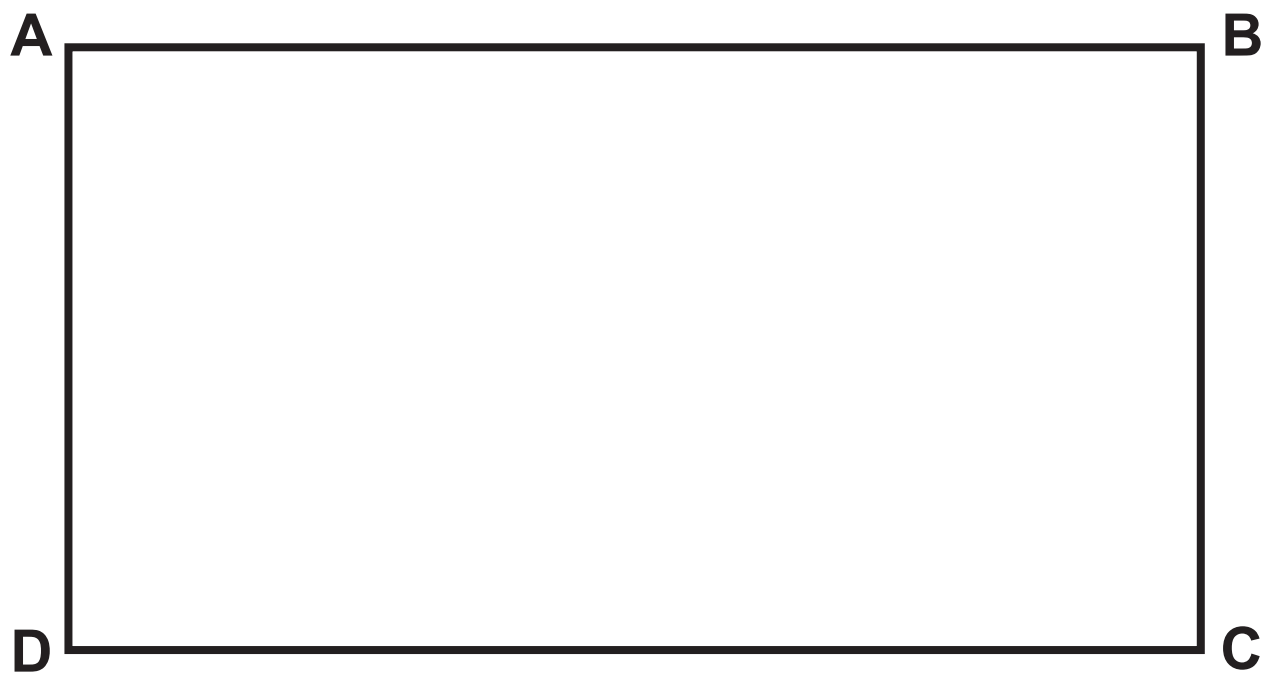

Scale 1 : 30

Question 19

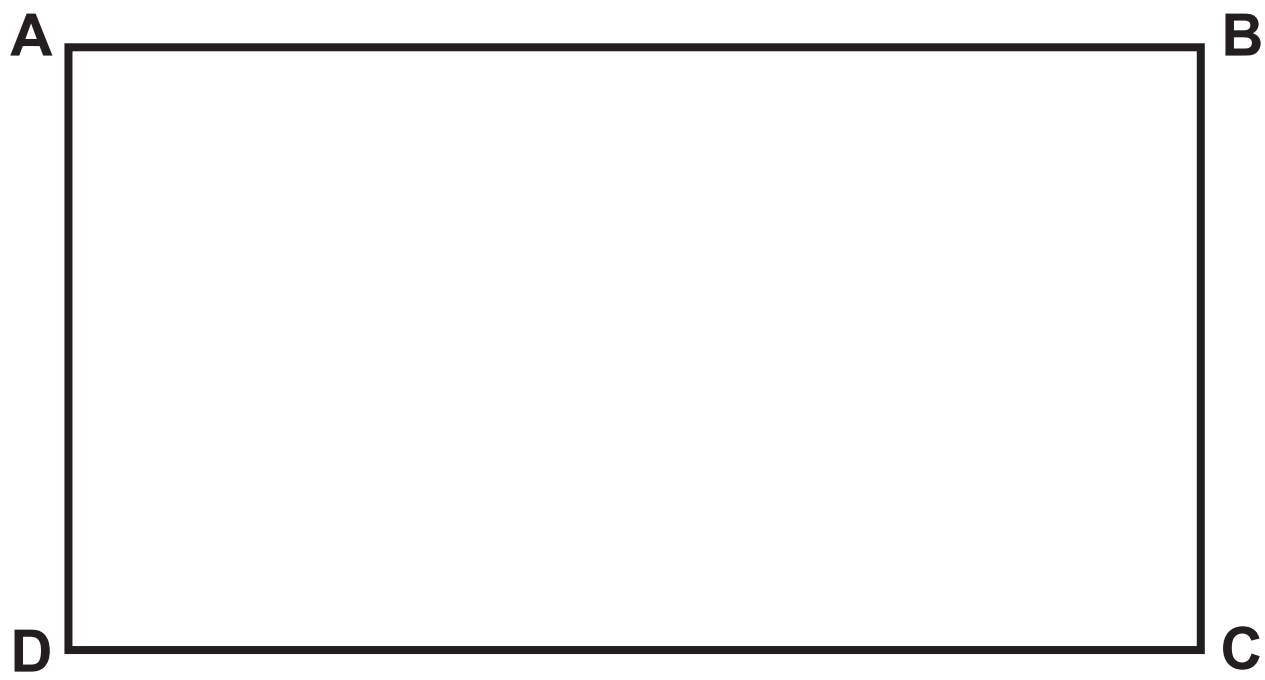

Scale 1 : 30

Question 20(b)

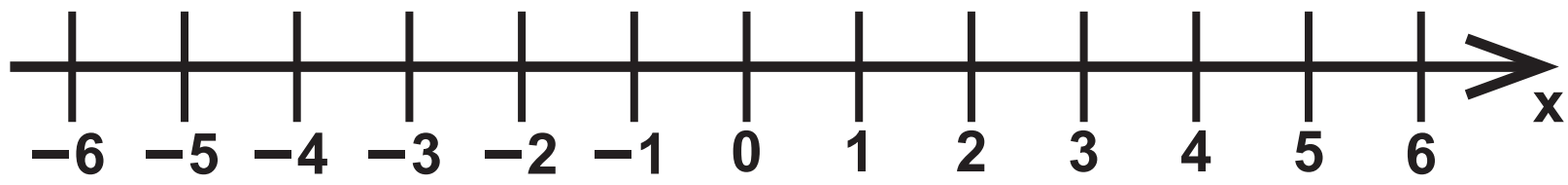

Question 20(b)

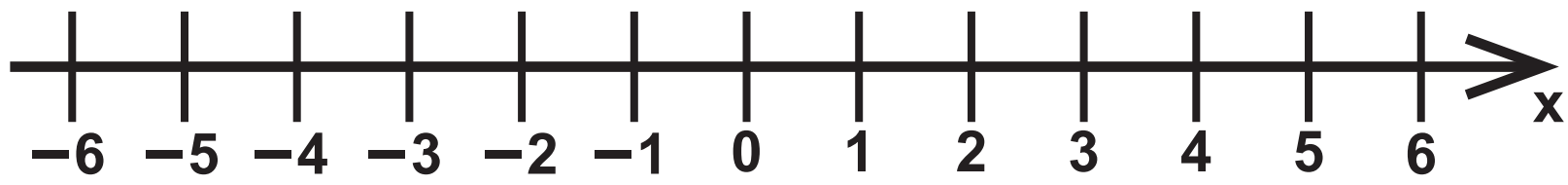

Question 21

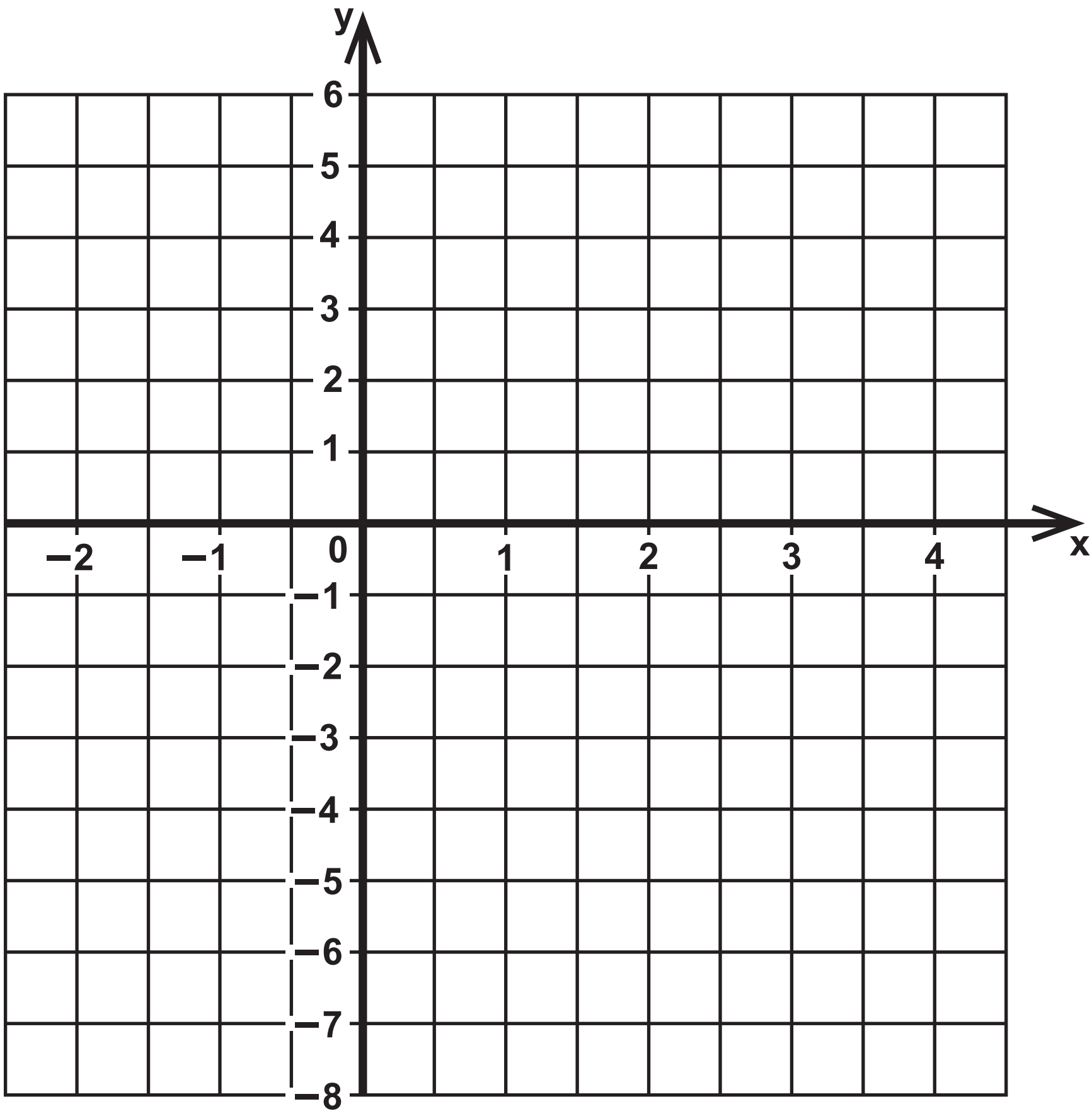

Question 21

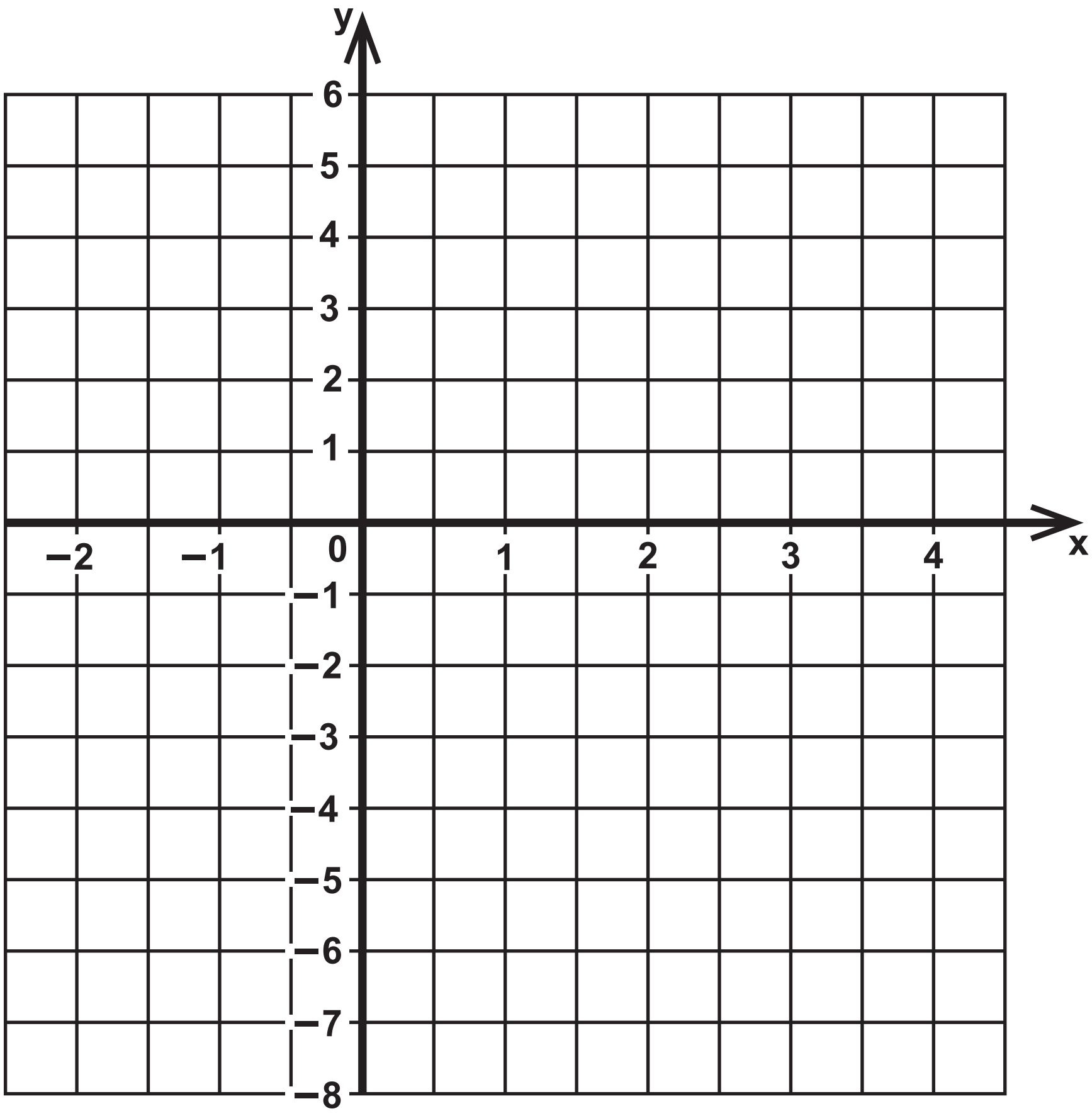

Question 22

Place	Number of students
Theme Park	10
Theatre	5
Sports Centre	8
Seaside	7

Question 23

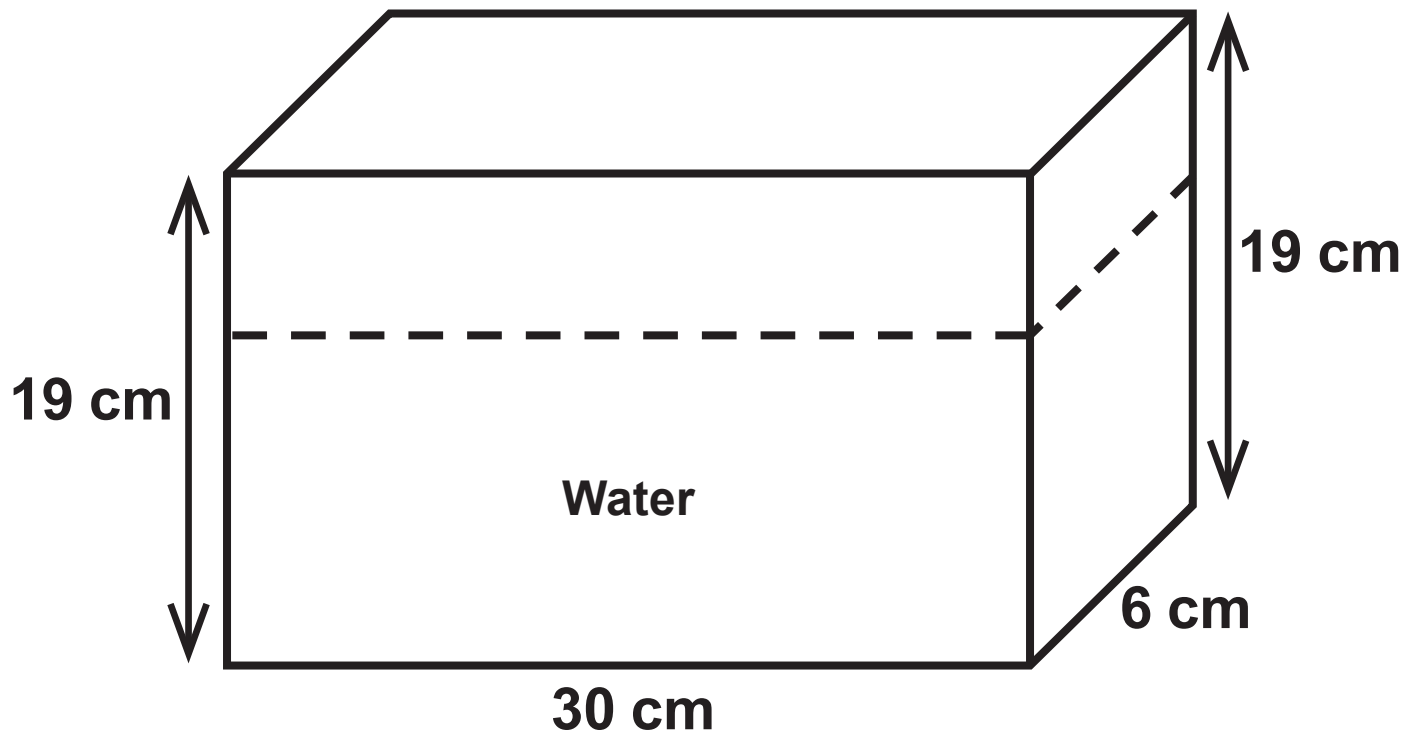

Question 24

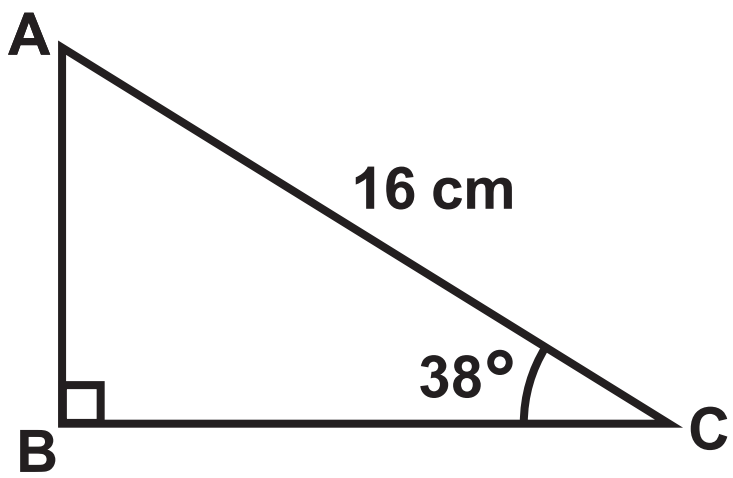